Name _____

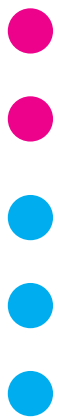

G8(a)

Use these dots and a double mirror to answer these questions.

- Can you make a design with 5 red dots? _____
- Can you make a design with 5 blue dots? _____
- Can you make a design with 4 red dots and 4 blue dots? _____
- Can you make a design with 3 red dots? _____
- Can you make a design with 7 blue dots? _____

Name _____

G8(b)

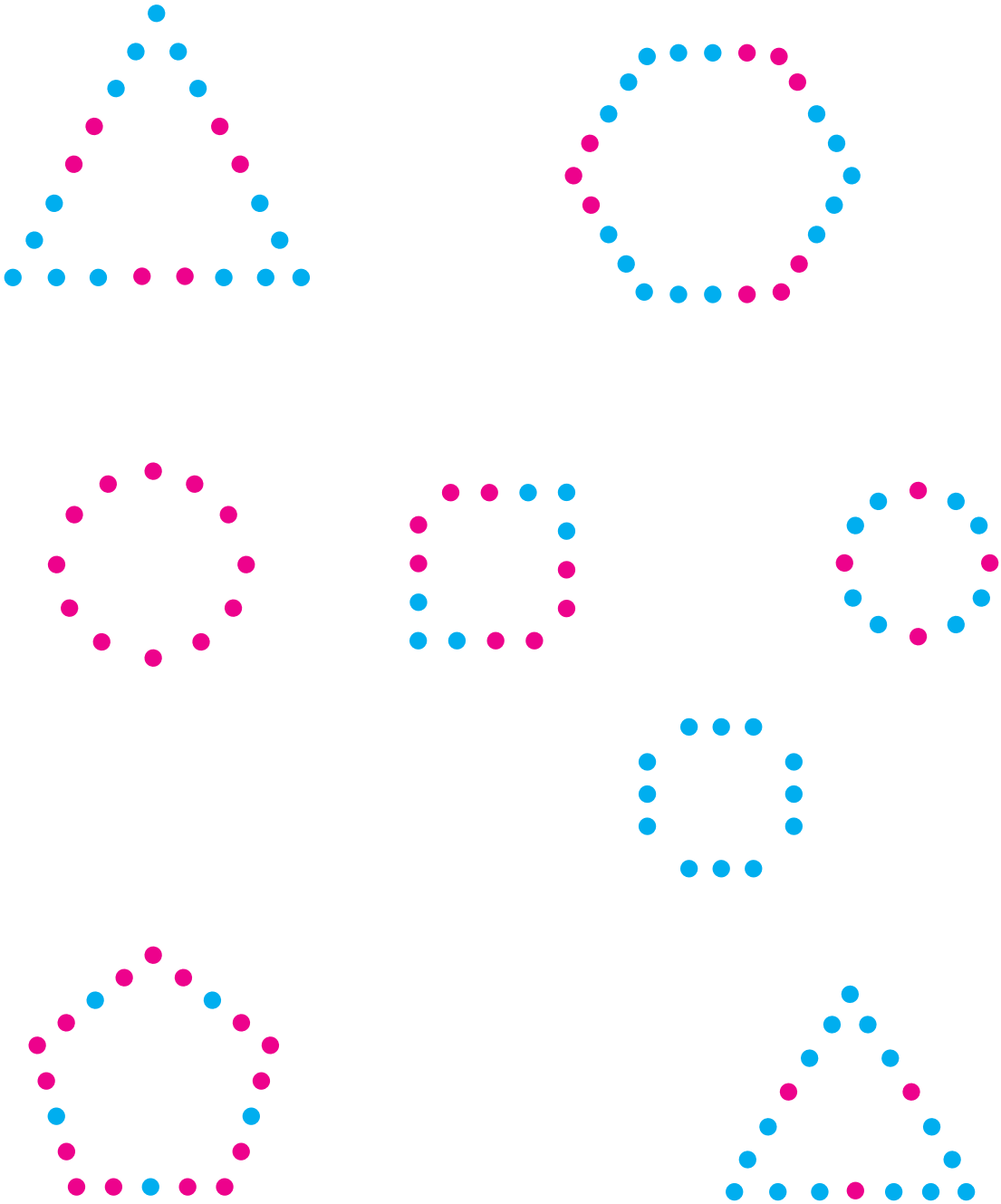

Name _____

G8(c)

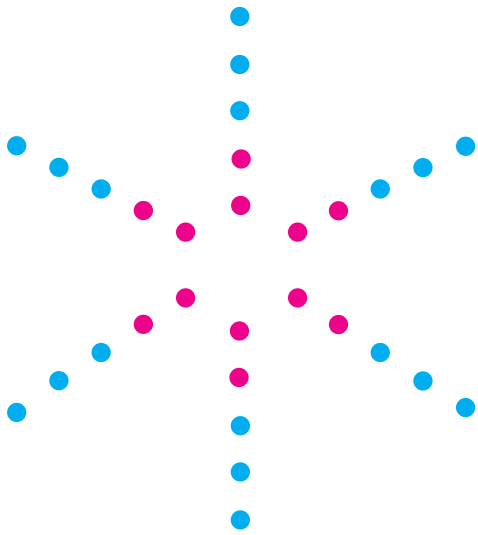

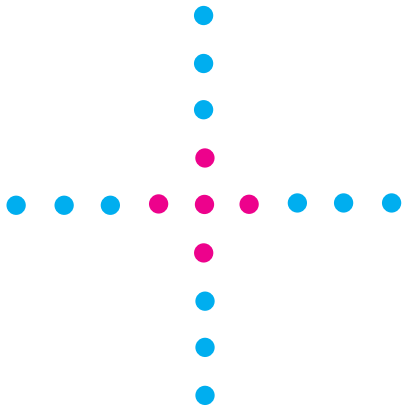

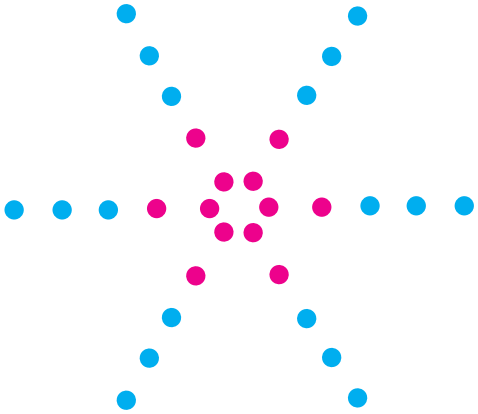

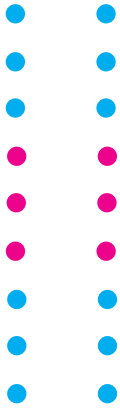

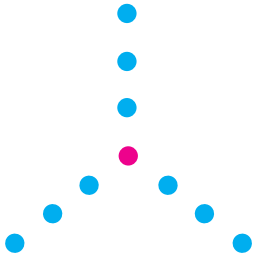

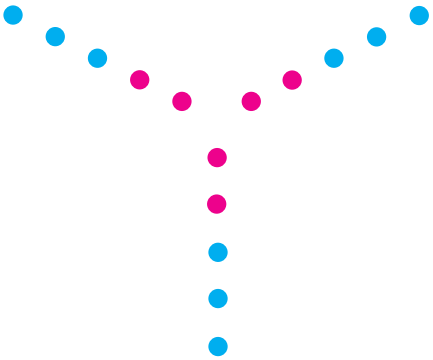

Name _____

G8(d)

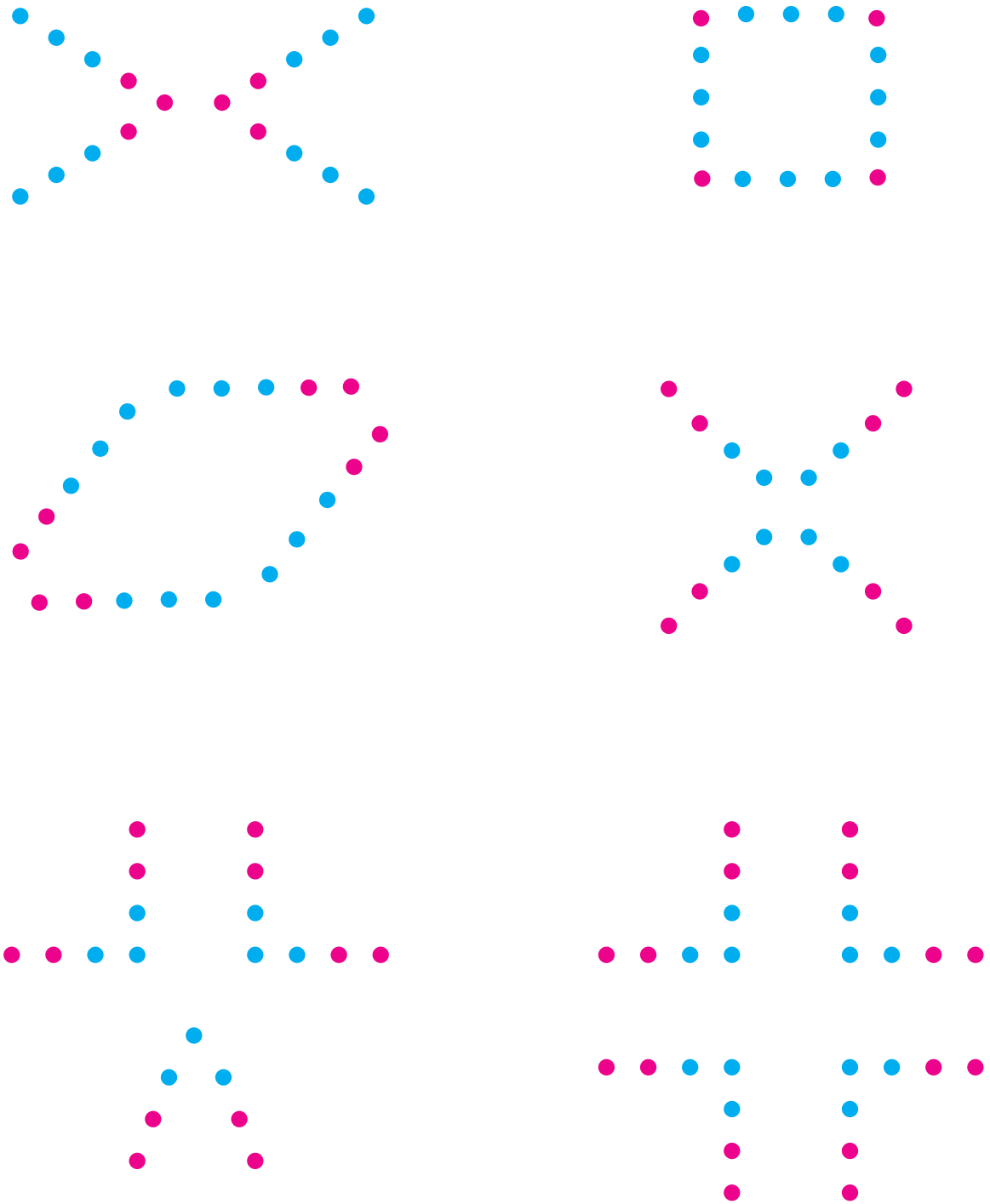

Name _____

G8(e)

ABCDEFGHIJKLMN
OPQRSTUVWXYZ

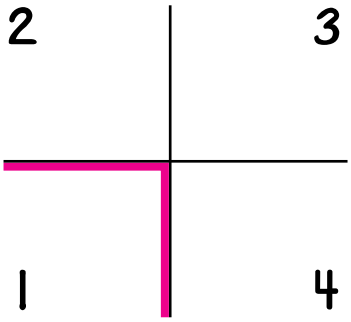

Classify each letter.

Different images in all four regions	Same images in regions 1 and 2	Same images in regions 1 and 3	Same images in regions 1 and 4	Same images in regions 1, 2, 3, and 4