Name _____

G4(a)

Use a mirror to solve these problems.

Can you see a full moon? _____

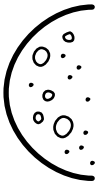

Can you fix the flat tire? _____

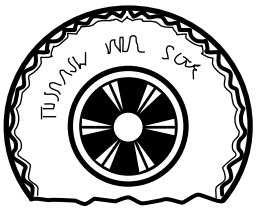

Can you see a boat with three sails? _____

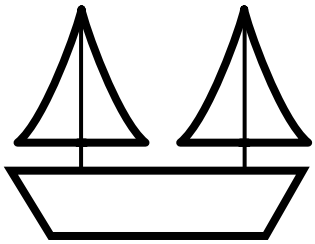

Can you see a stick-figure holding two flags? _____

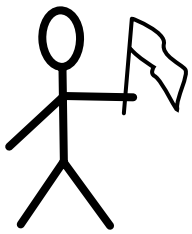

Can you see the dancer jump? _____

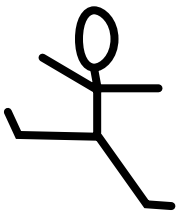

Can you see the boy smile? _____

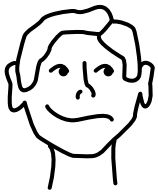

Can you read Boris's message? _____

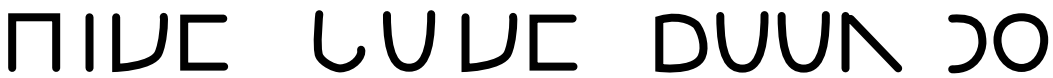

Name _____

G4(b)

Use these patterns and a mirror to see each of the designs on Worksheet G4(c)

1

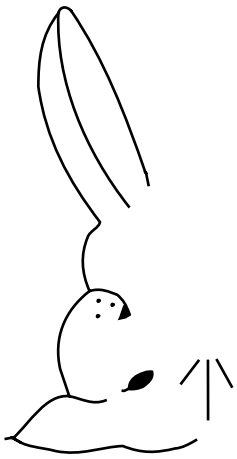

2

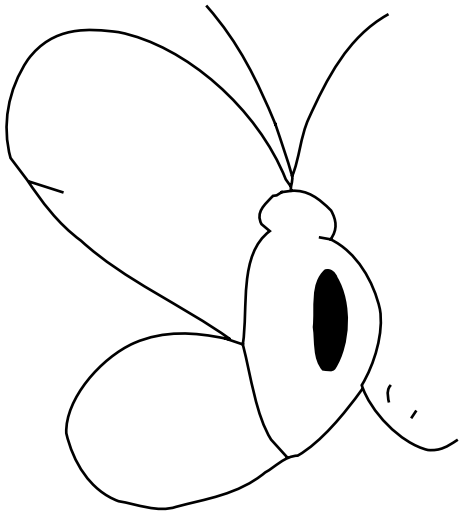

3

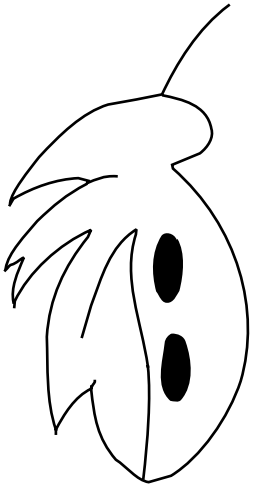

4

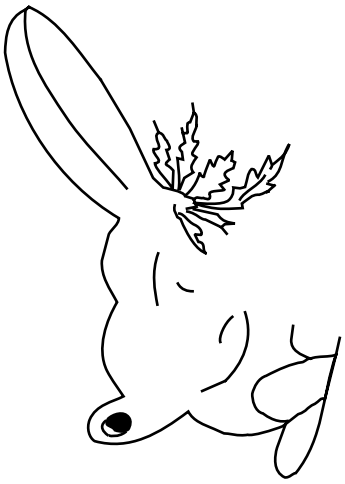

5

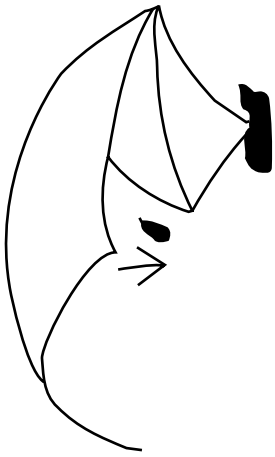

6

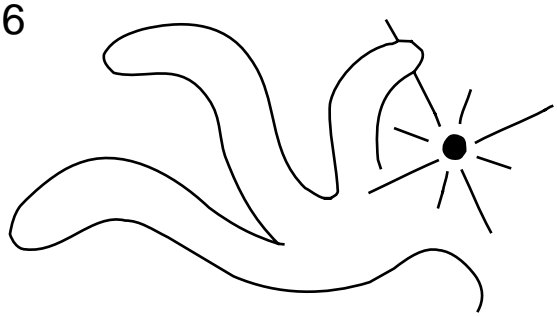

Name _____

G4(c)

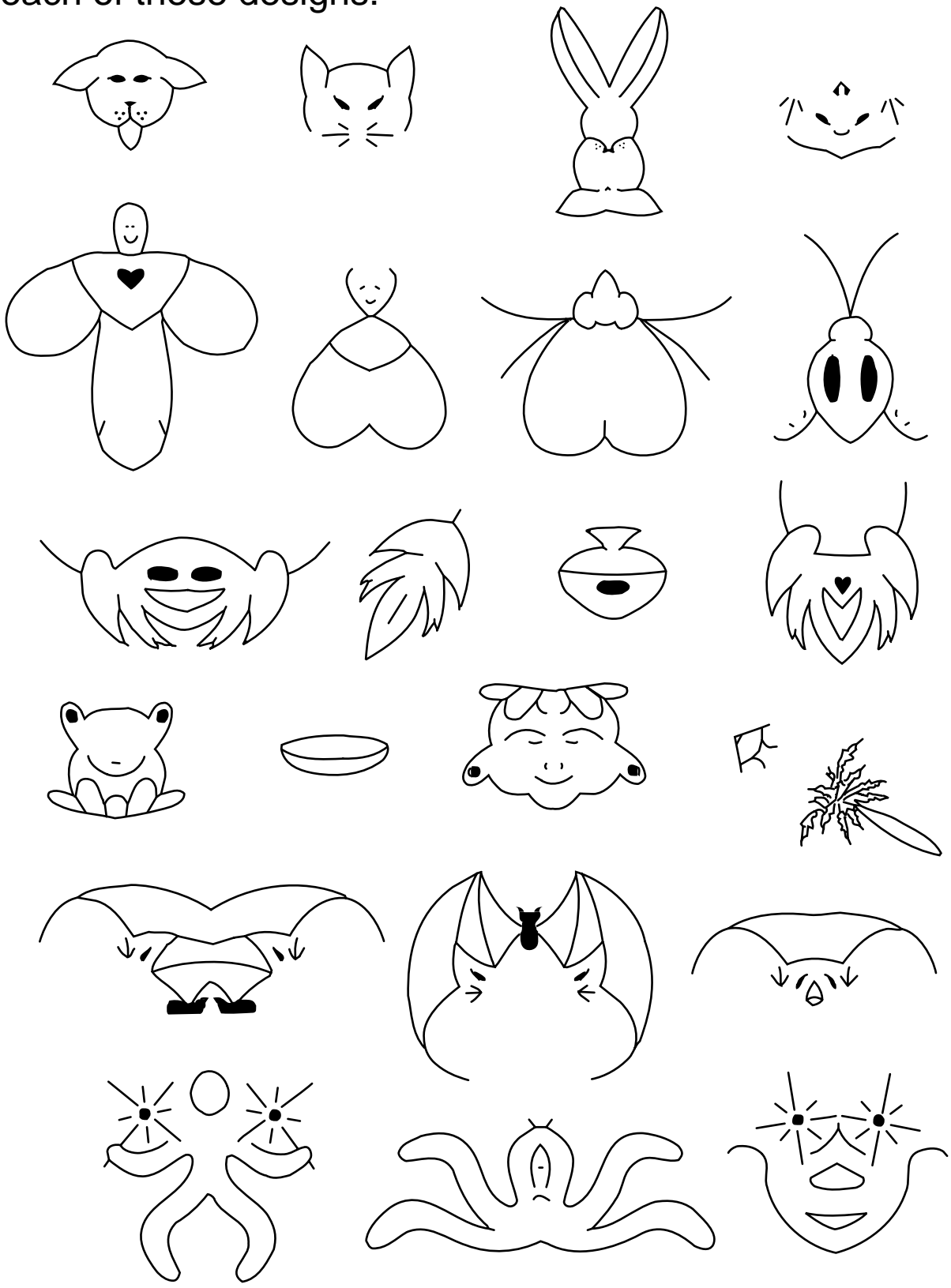

Use the patterns on Worksheet G4(b) and a mirror to see each of these designs.

Name _____

G4(d)

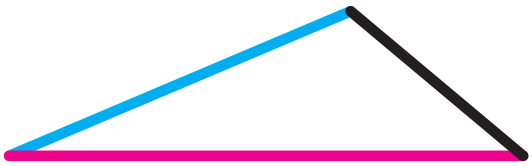

Use this triangle and a mirror to see the designs on Worksheets G4(e), (f), and (g).

Name _____

G4(e)

Which of these designs can be seen using a mirror and the triangle on Worksheet G4(d)?

1

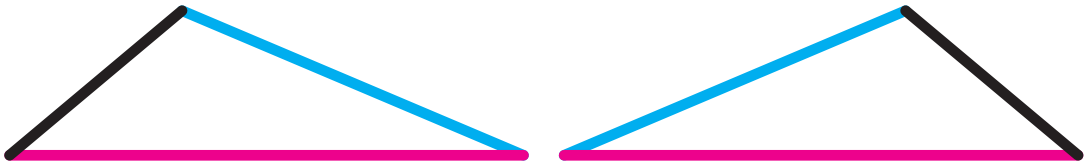

2

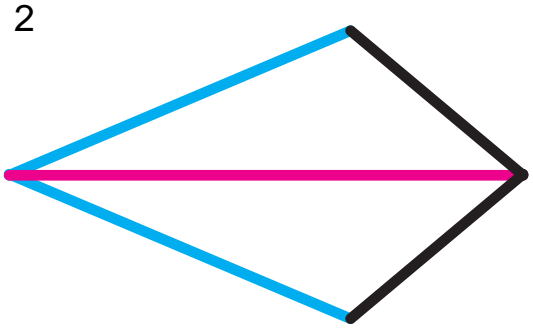

3

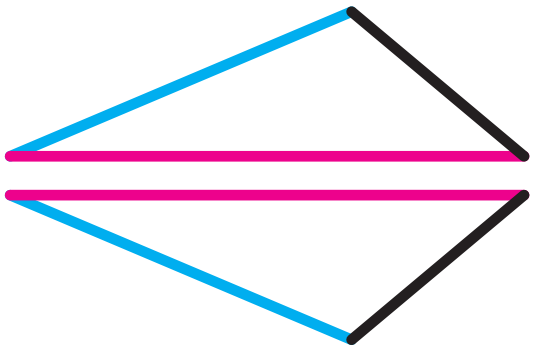

4

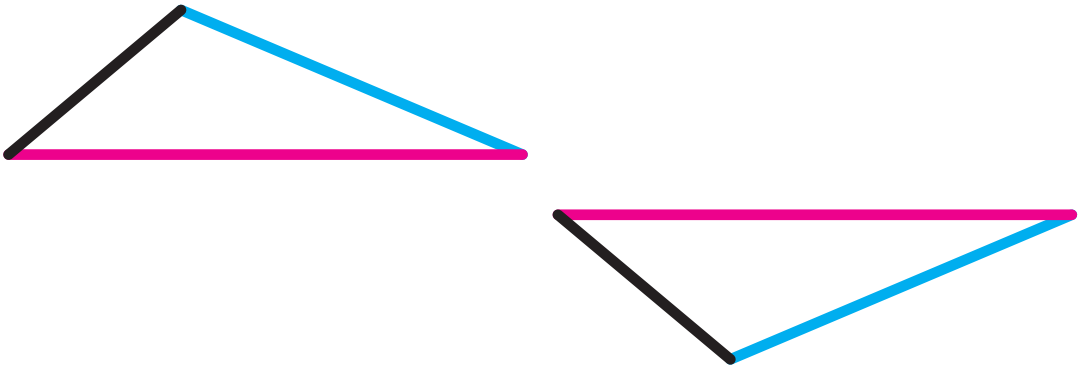

5

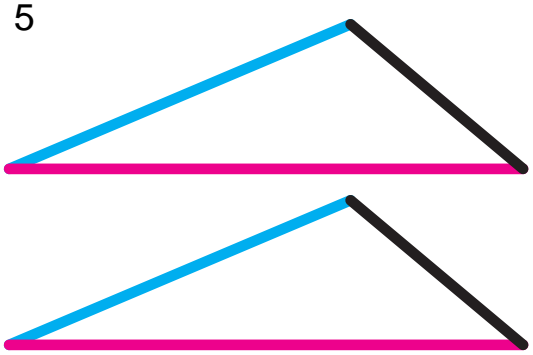

6

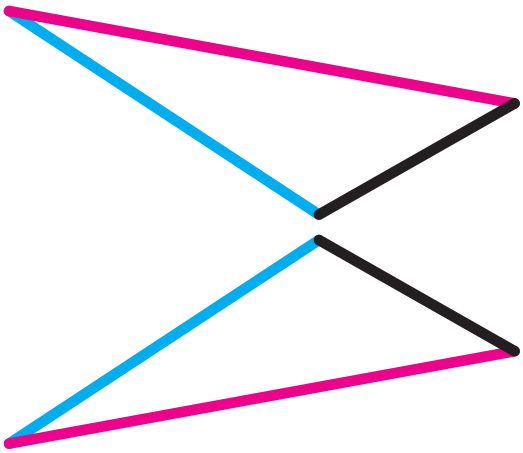

Name _____

G4(f)

Which of these designs can be seen using a mirror and the triangle on Worksheet G4(d)?

7

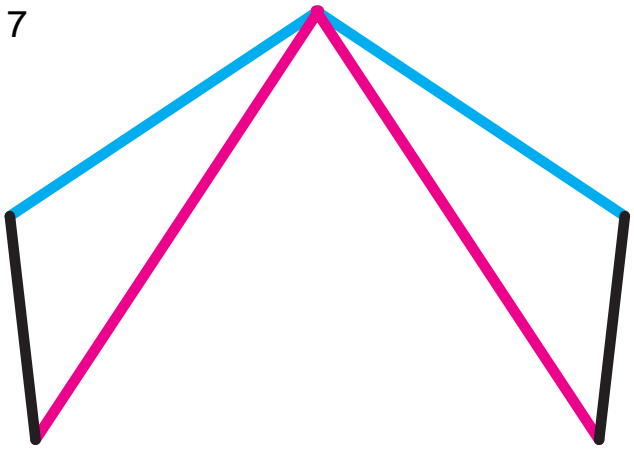

8

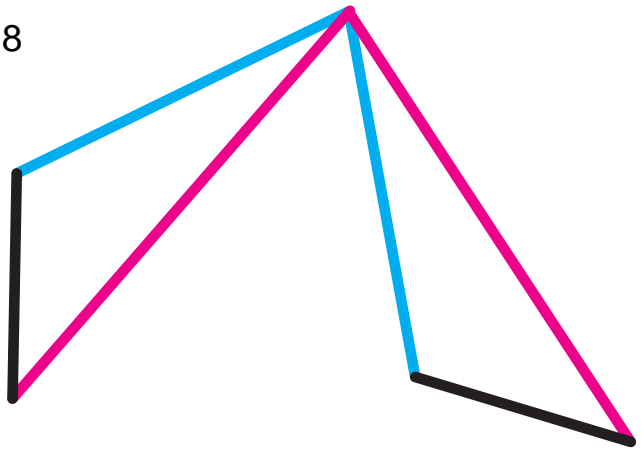

9

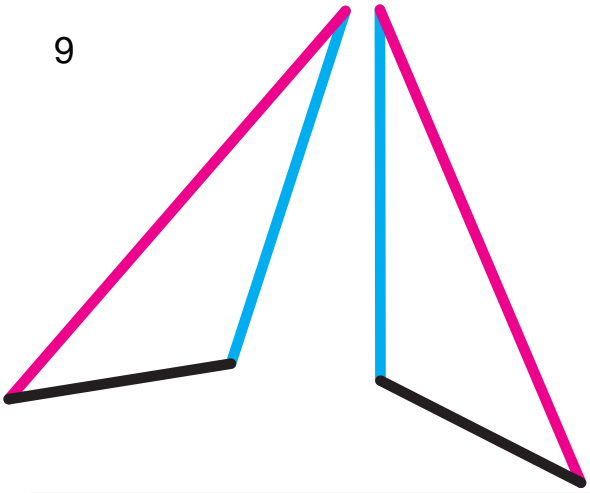

10

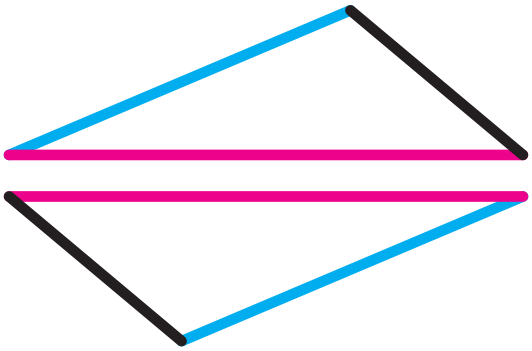

11

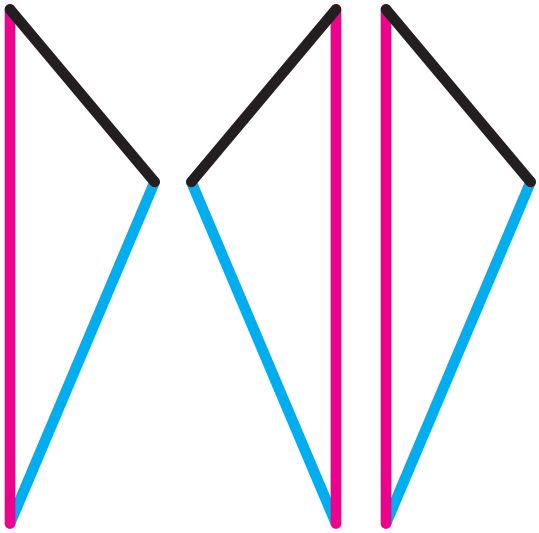

12

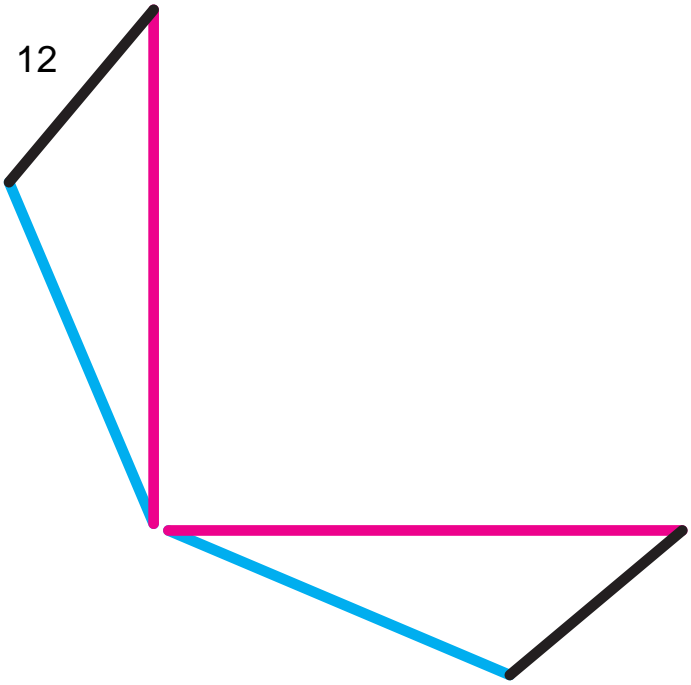

Name _____

G4(g)

Which of these designs can be seen using a mirror and the triangle on Worksheet G4(d)?

13

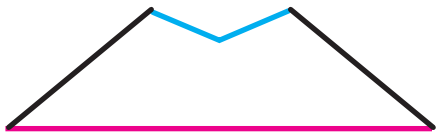

14

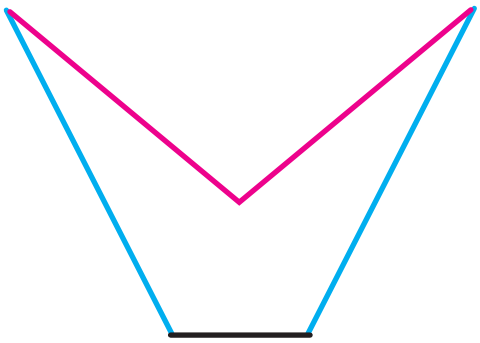

15

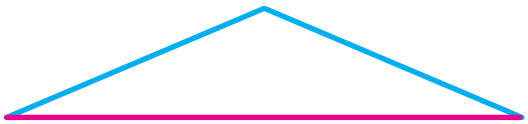

16

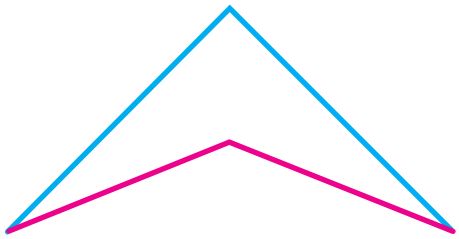

17

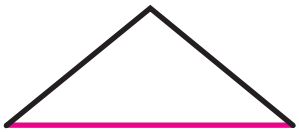

18

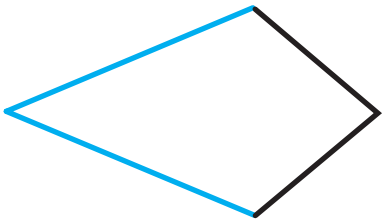

19

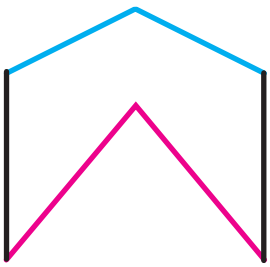

20

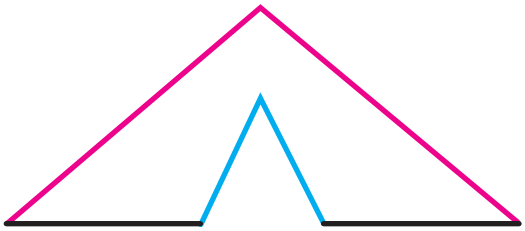

Name _____

G5 *

These designs can be seen using a triangle and a mirror. Draw a line segment to show where the mirror would be in each of these designs. Use a mirror to check your work.

a

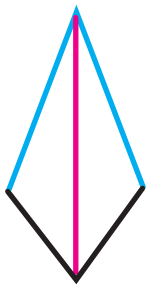

b

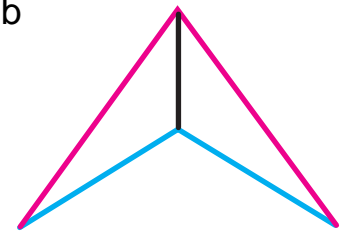

c

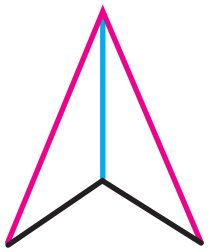

d

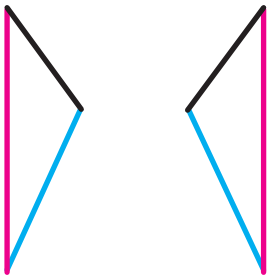

e

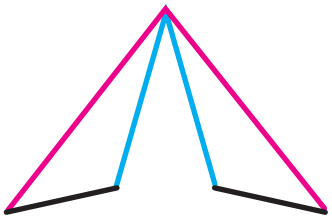

f

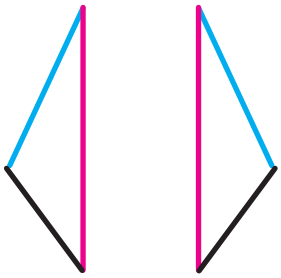

g

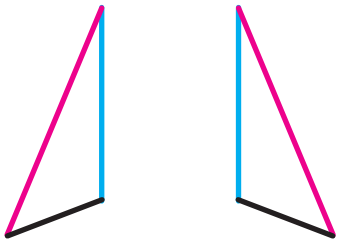

h

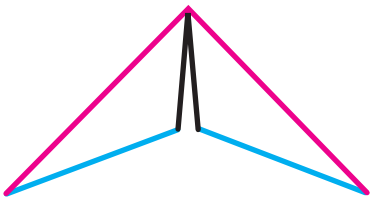

Name _____

G5 **

These designs can be seen using a triangle and a mirror. Draw a line segment to show where the mirror would be in each of these designs. Use a mirror to check your work.

a

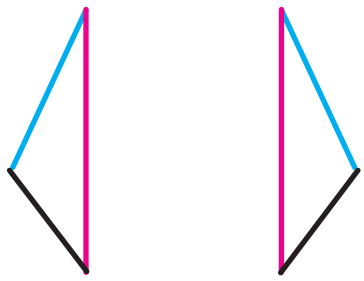

b

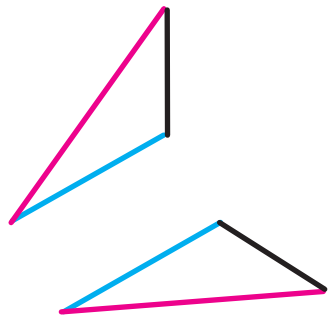

c

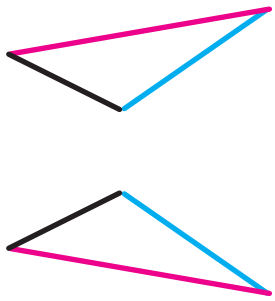

d

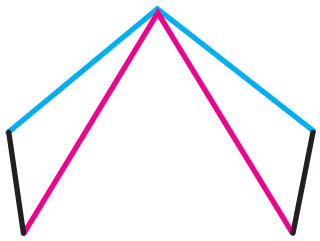

e

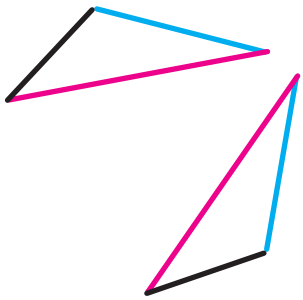

f

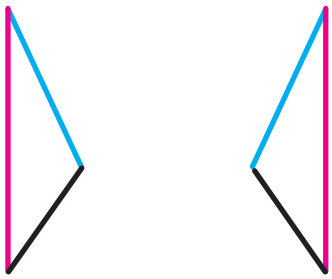

Name _____

G5 ***

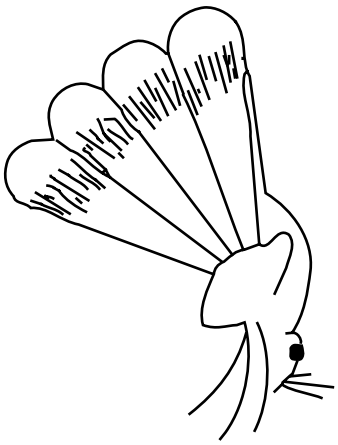

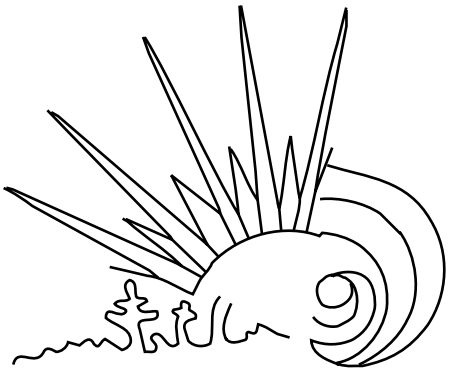

Which of these designs can be seen using a mirror and one of the patterns above?

1. Clamshell _____
2. Daisy _____
3. Mouse _____
4. Snowman _____
5. Hand Fan _____
6. Spiral _____
7. Full Sun _____
8. Snowflake _____
9. Sunset _____
10. Joker's Face _____